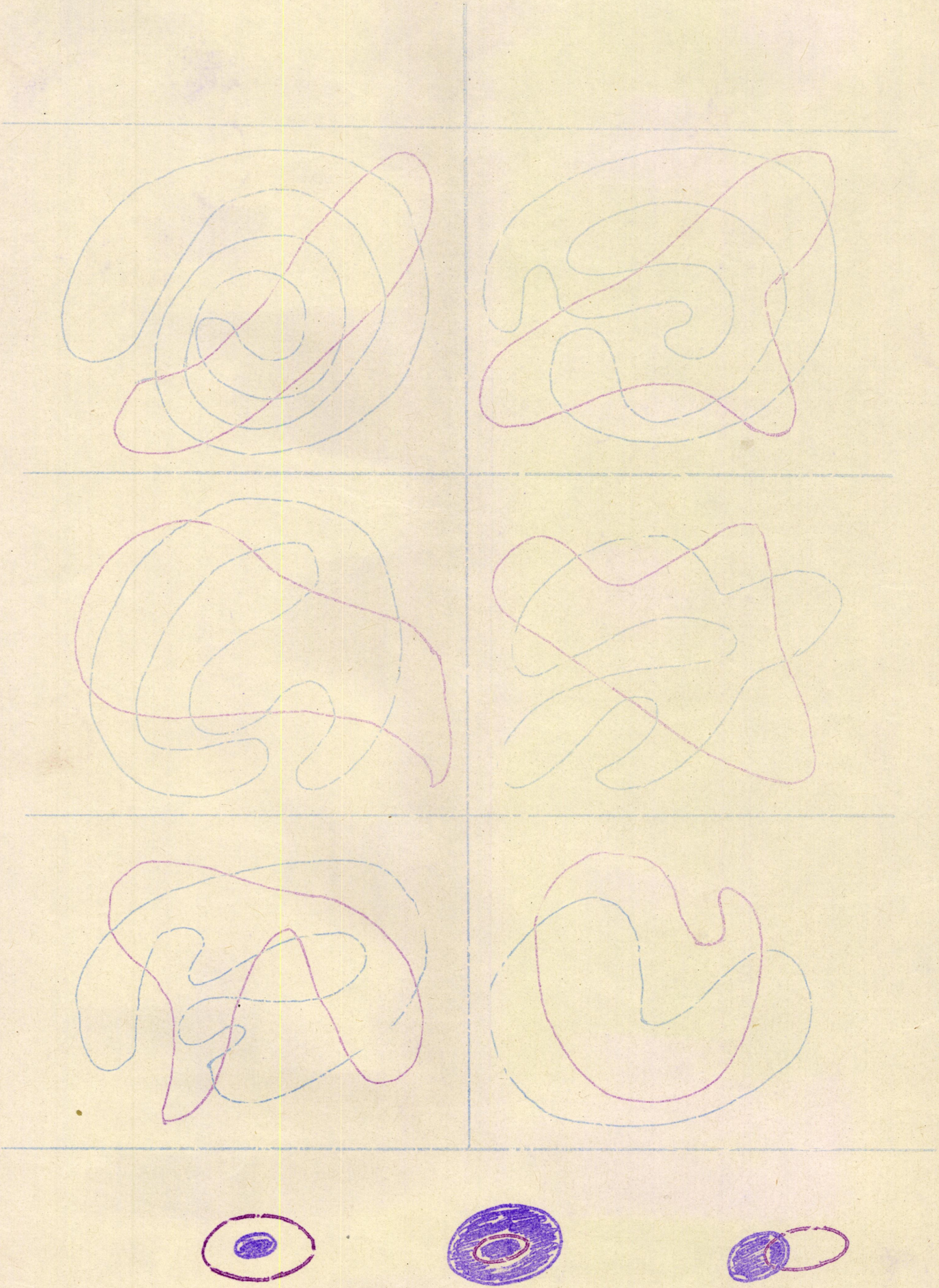

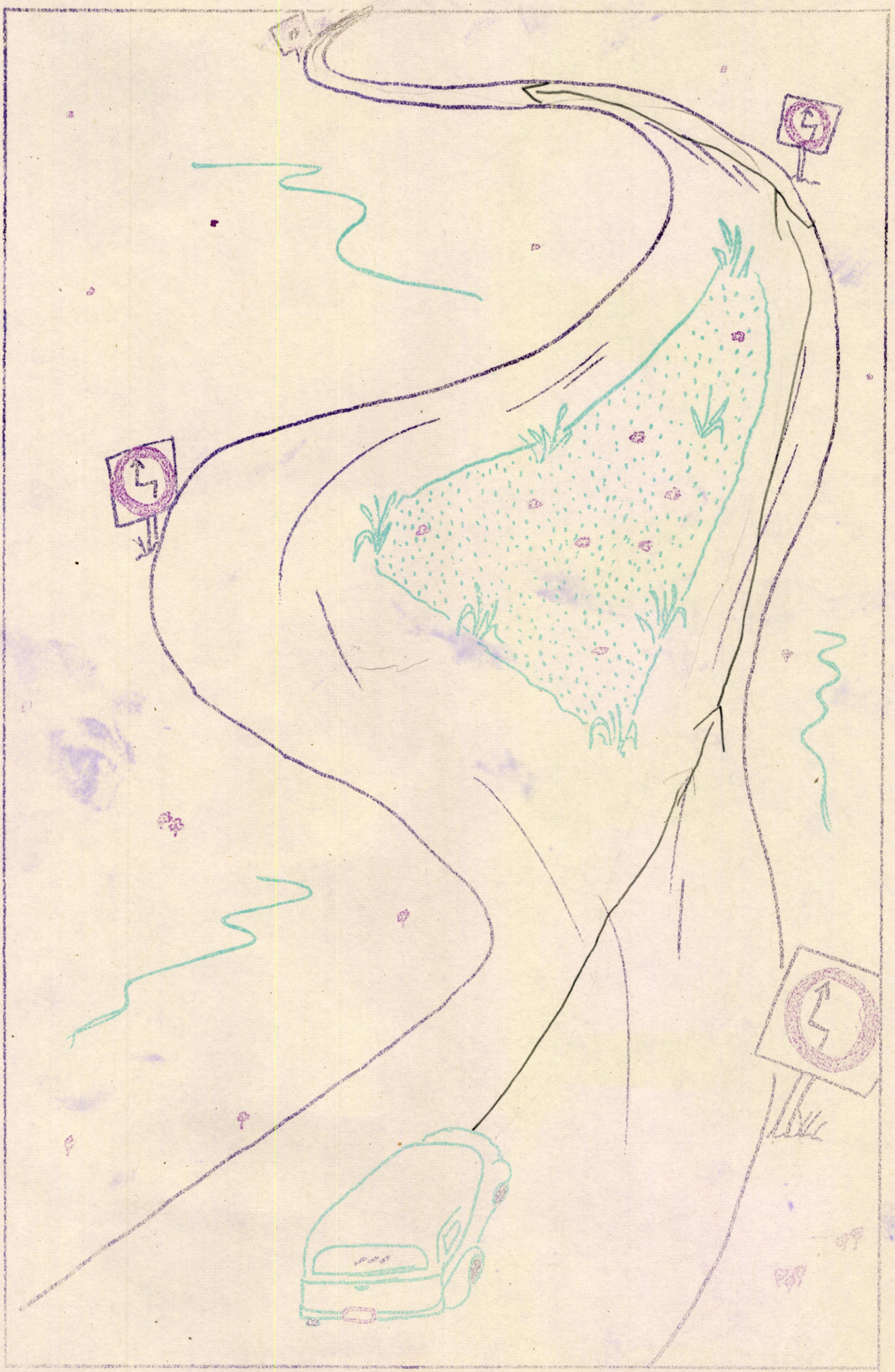

11)

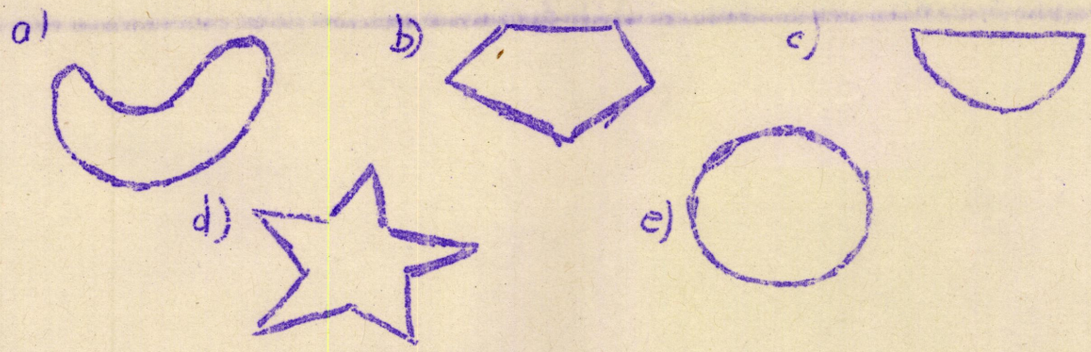

Classifica as seguintes curvas em concavas e convexas.

12)

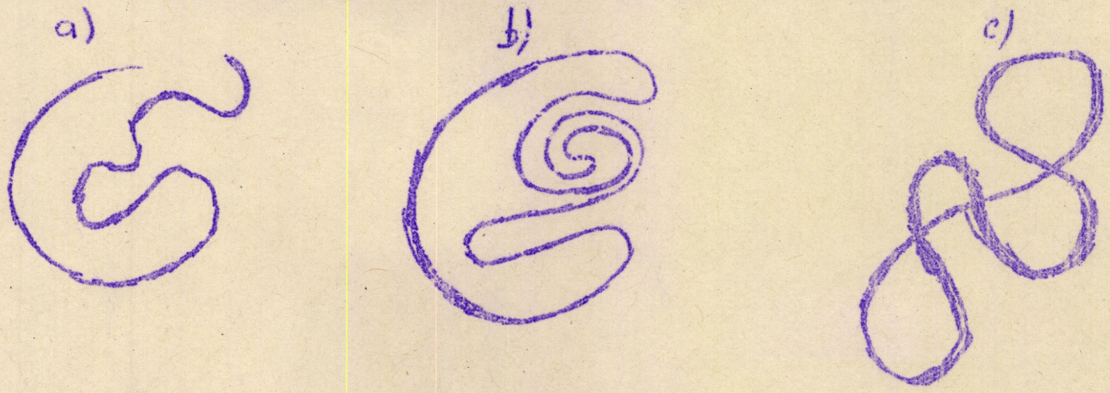

Classifica as seguintes curvas em fechadas e abertas.

13)

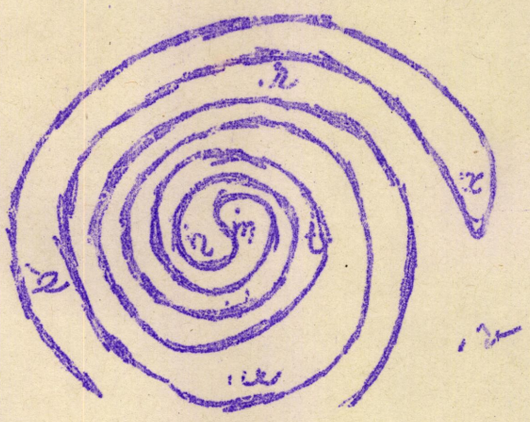

Determina os pontos representados abaixo que são interiores à curva C

14) Representa, em diagrama, os conjuntos A e B disjuntos

1) Representa em diagrama, os conjuntos C, D, com $D \supset C$

FICHA I

TOPOLOGIA

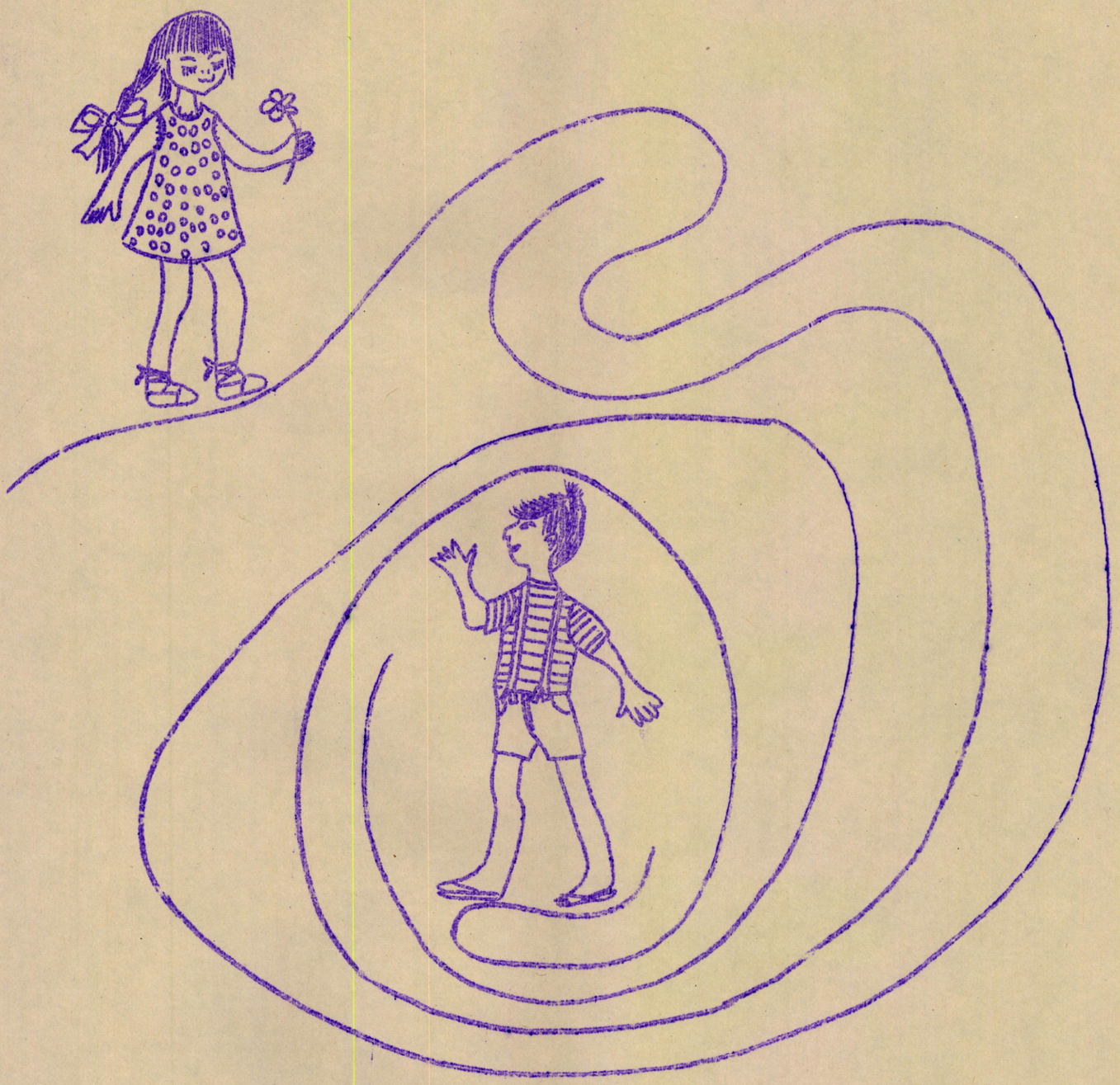

Paulo e Maria passeiam junto a estes muros.

Podem eles encontrar-se?

Ponha as réguas vermelhas sobre o muro de Paulo e as réguas azuis sobre o muro de Maria.