Atividades preliminares para a sistematização do estudo das frações:

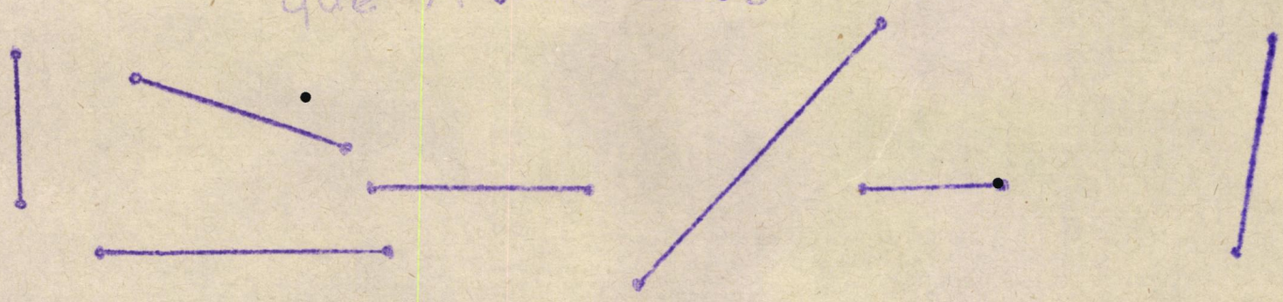

Cubra de azul os segmentos de mesmo comprimento que A B

Trace cinco segmentos de mesmo comprimento

Você traçou SEGMENTOS CONGRUENTES

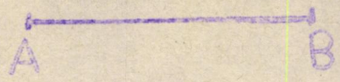

Trace três segmentos congruentes a

fol.2

Quantos segmentos congruentes a ⊢——⊣ ?

A B

( )

( )

( )

( )

( )

( )

( )

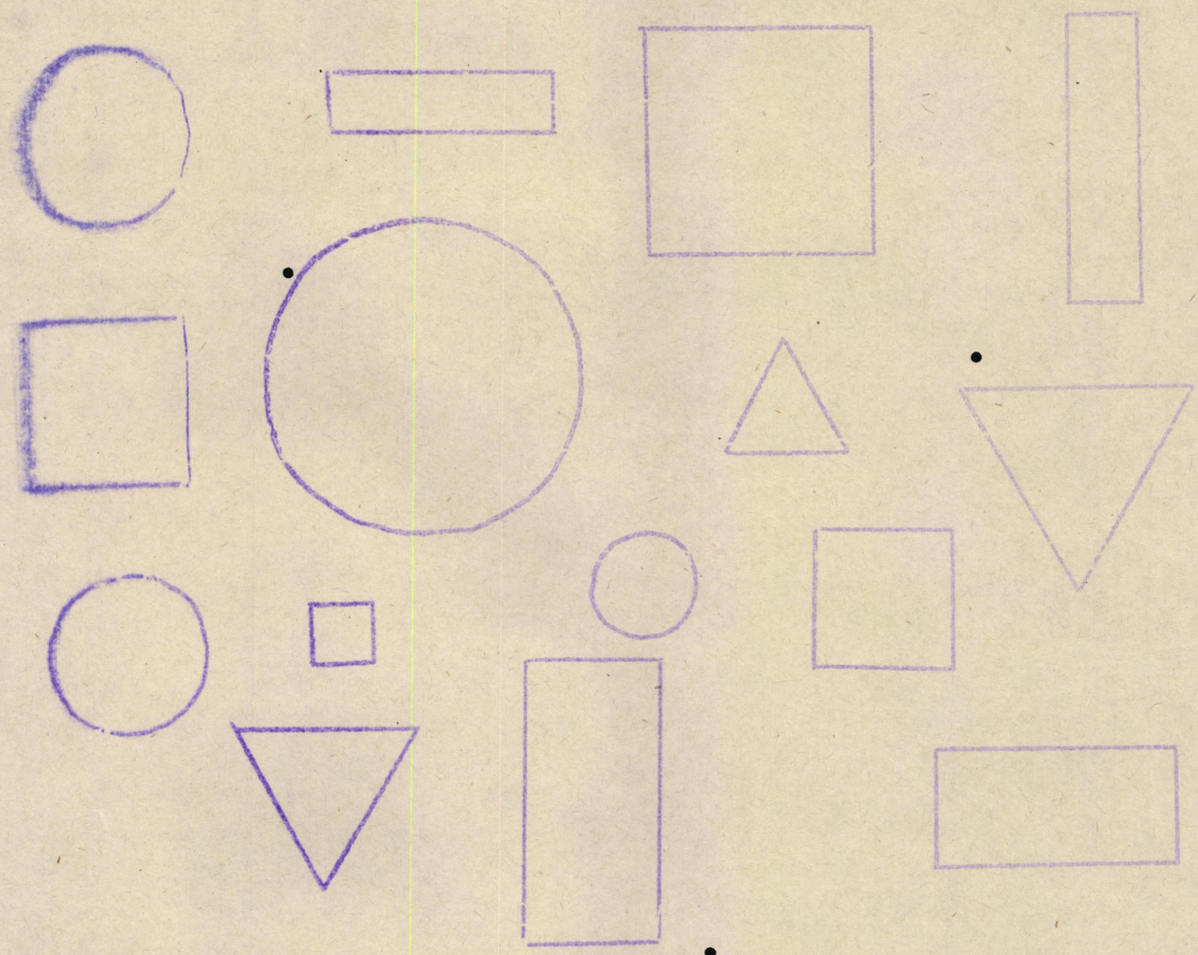

Pinte da mesma côr as figuras de mesma forma

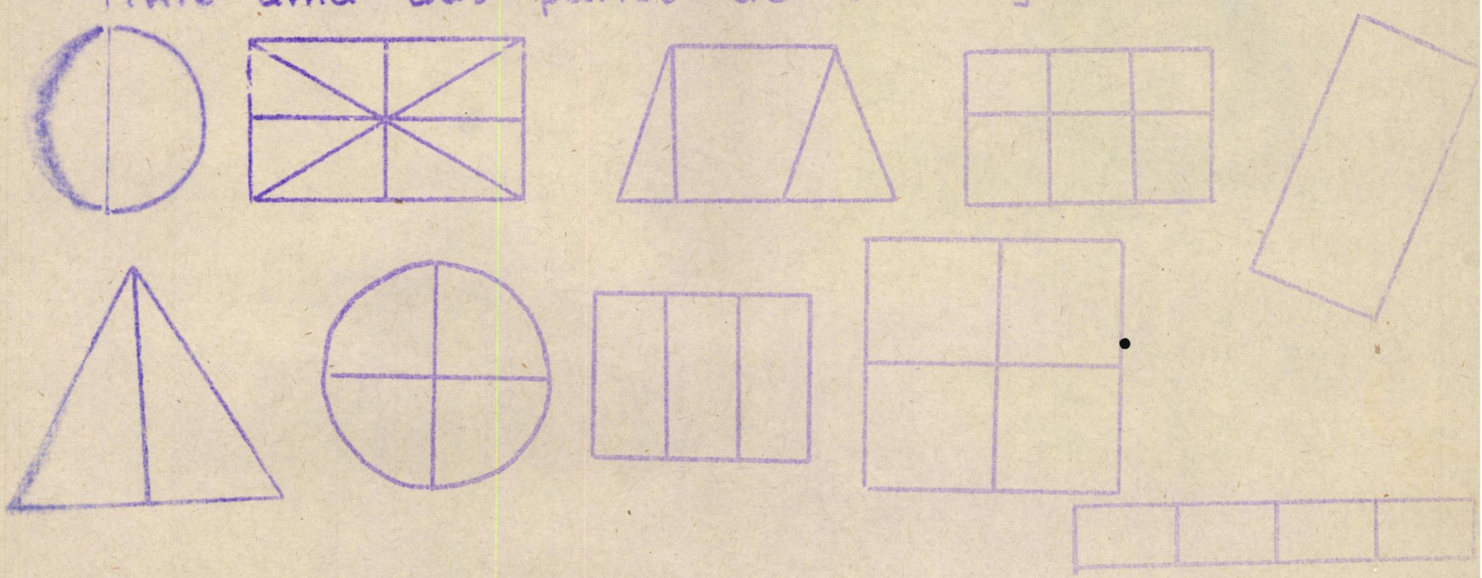

Assinale as figuras
em que tôdas as partes são do mesmo tamanho.
Pinte uma das partes de cada figura assinalada.

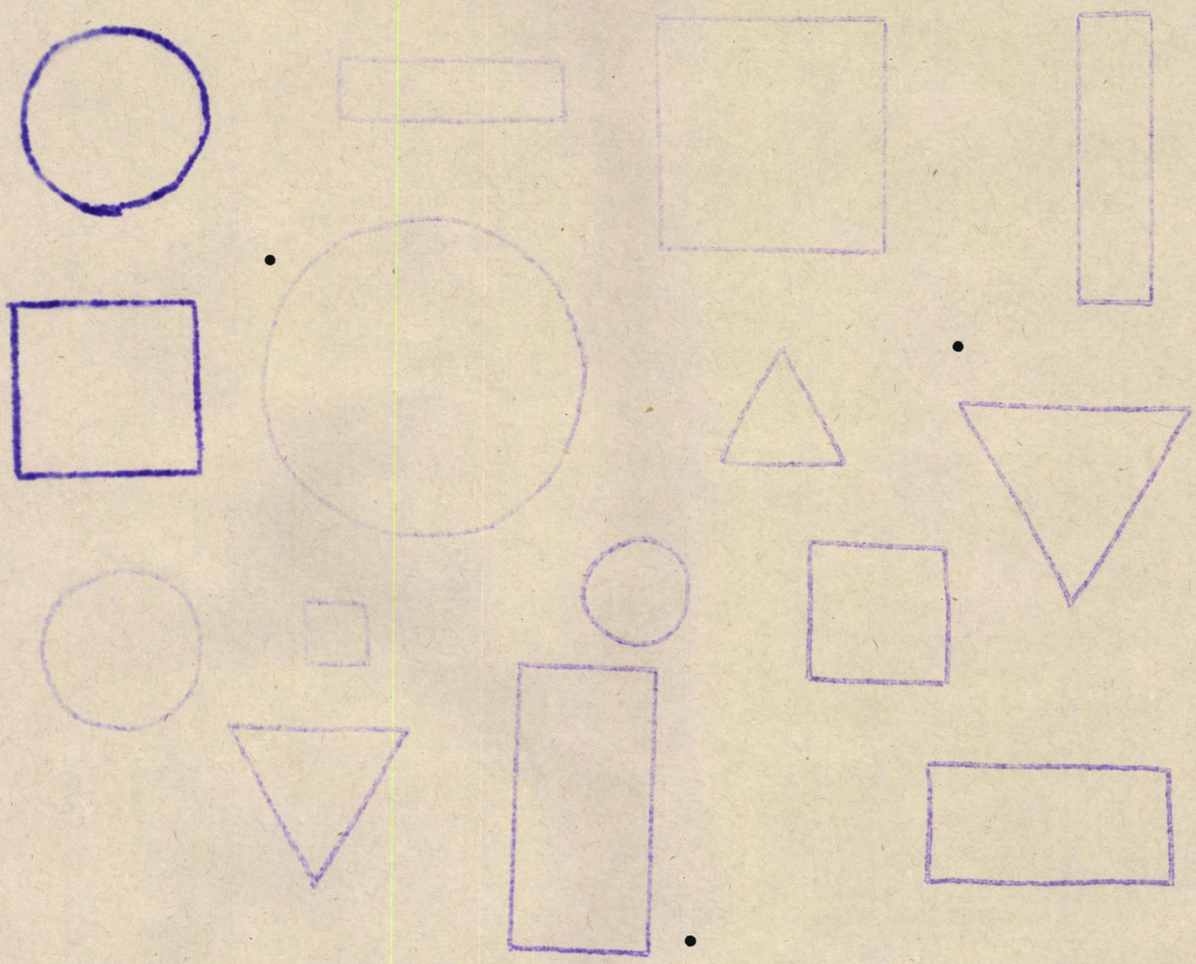

Pinta da mesma côr as figuras da mesma forma e mesmo tamanho:

Fol. 5

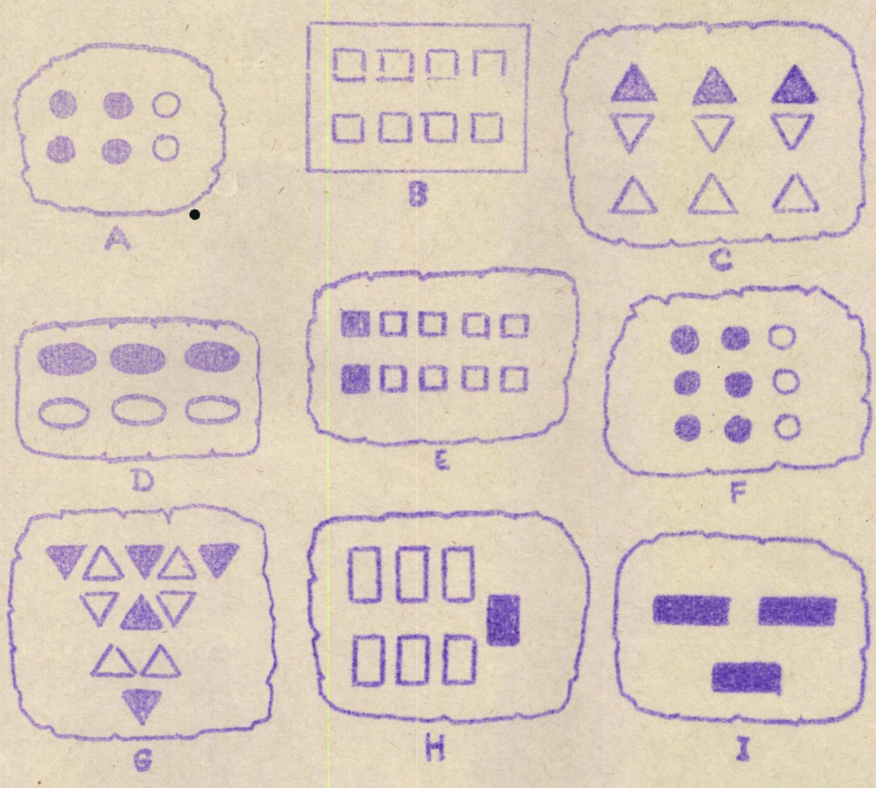

Complete o quadro de acôrdo com as figuras:

FIGURA	PARTES PINTADAS	Total de partes	PAR ORDENADO
A	4	8	(4,8)
B			
C			
D			
E			
F			
G			
H			
I			

- fal 4 -

1o B. 6

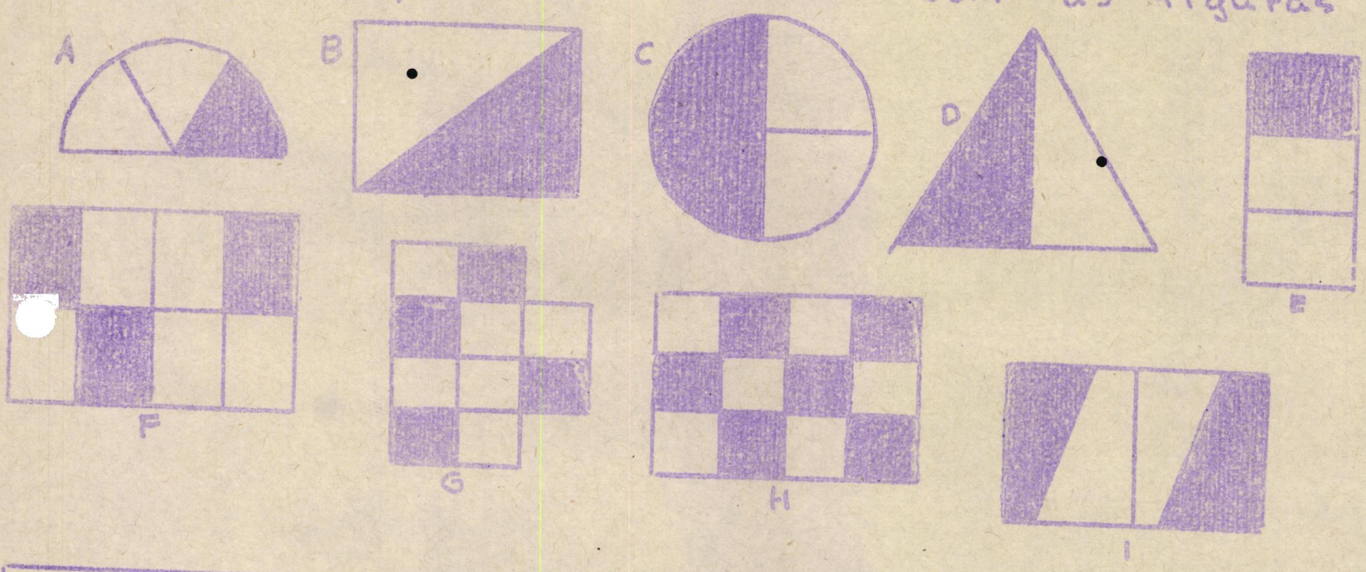

Complete o quadro de acôrdo com as figuras

Figura	Partes pintadas	Total das partes	Par ordenado
A	1	3	(1,3)
B			
C			
D			
E			
F			
G			
H			
I			

PINTAR AS PARTES DE CADA FIGURA DE ACÔRDO COM O QUADRO:

fol. 76

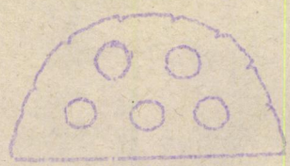

A

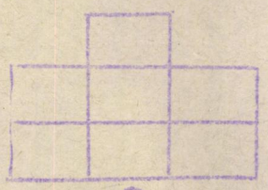

B

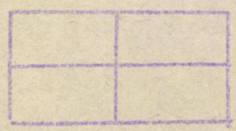

C

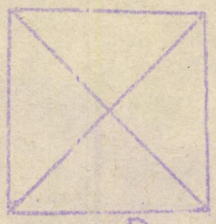

D

A	(2,5)
B	(3,7)
C	(1,4)
D	(3,4)
E	(1,5)
F	(3,5)
G	(4,4)
H	(3,6)
I	(5,5)

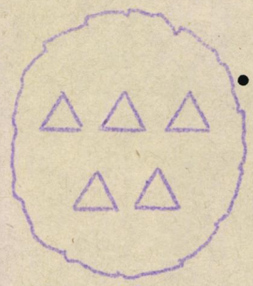

E

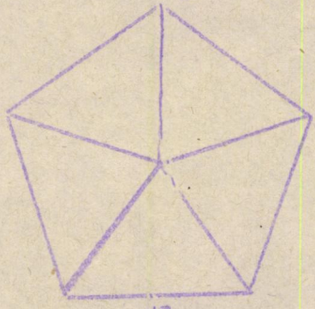

F

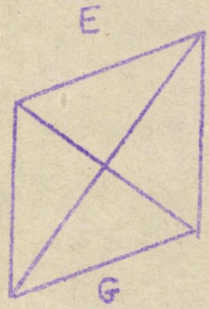

G

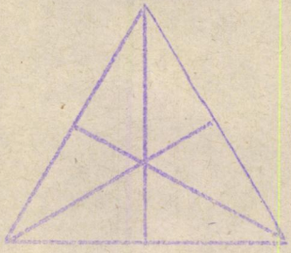

H

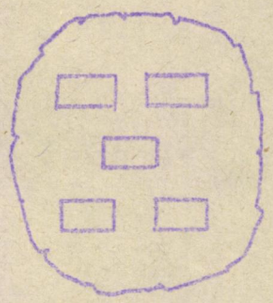

I

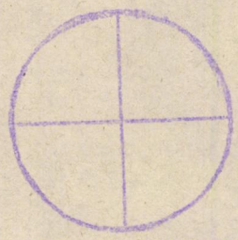

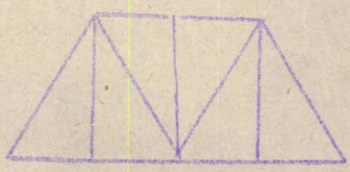

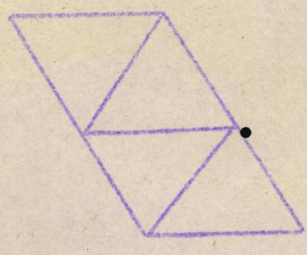

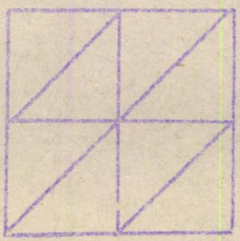

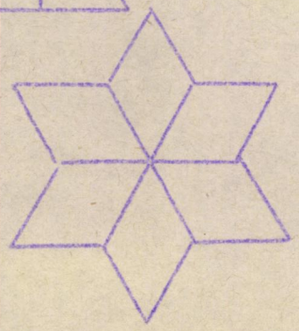

PINTE METADE DE CADA FIGURA E ASSOCIA O PAR ORDENADO CORRESPONDENTE:

fol. 8

VAMOS USAR FRAÇÃO

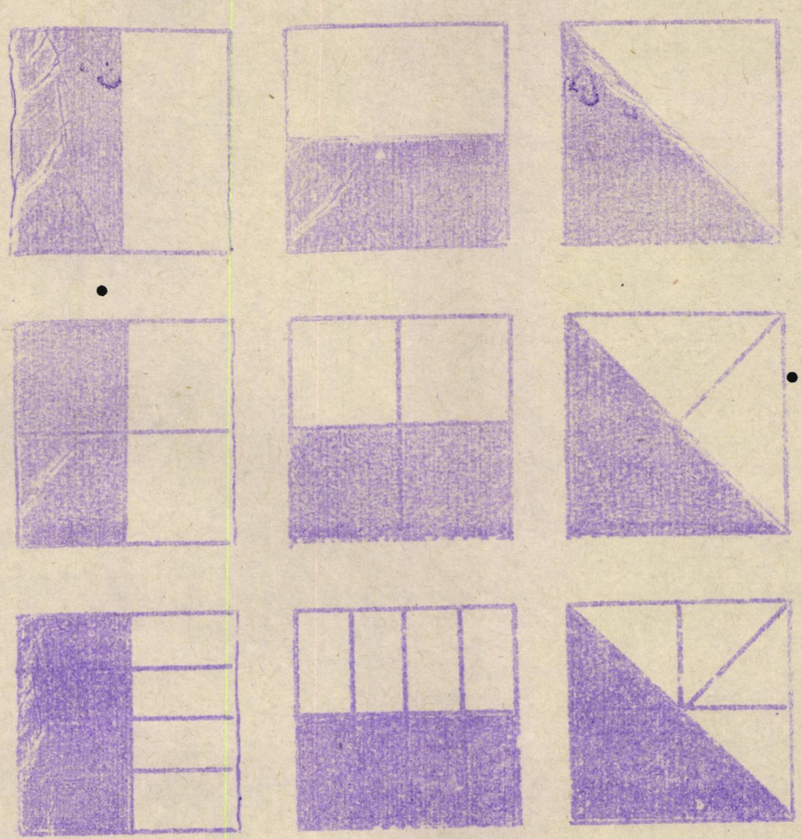

ASSOCIE A CADA FIGURA O PAR ORDENADO CORRESPONDENTE:

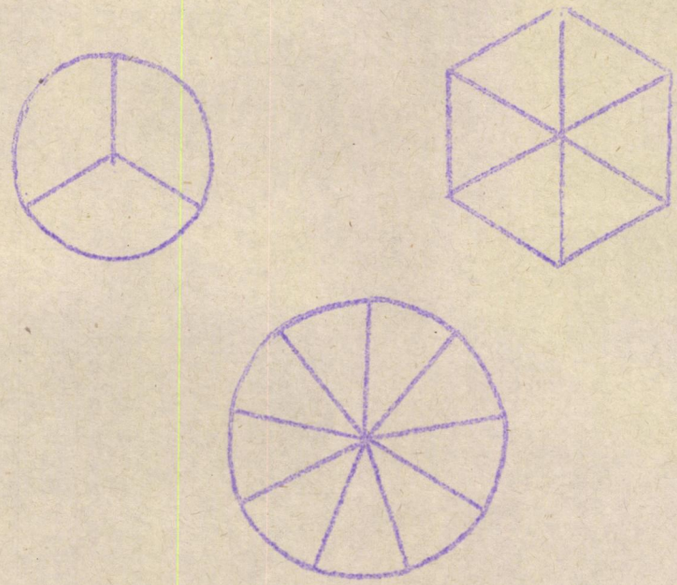

PINTE A TERÇA PARTE DE CADA FIGURA

E ASSOCIE O PAR ORDENADO CORRESPONDENTE:

fol. 9

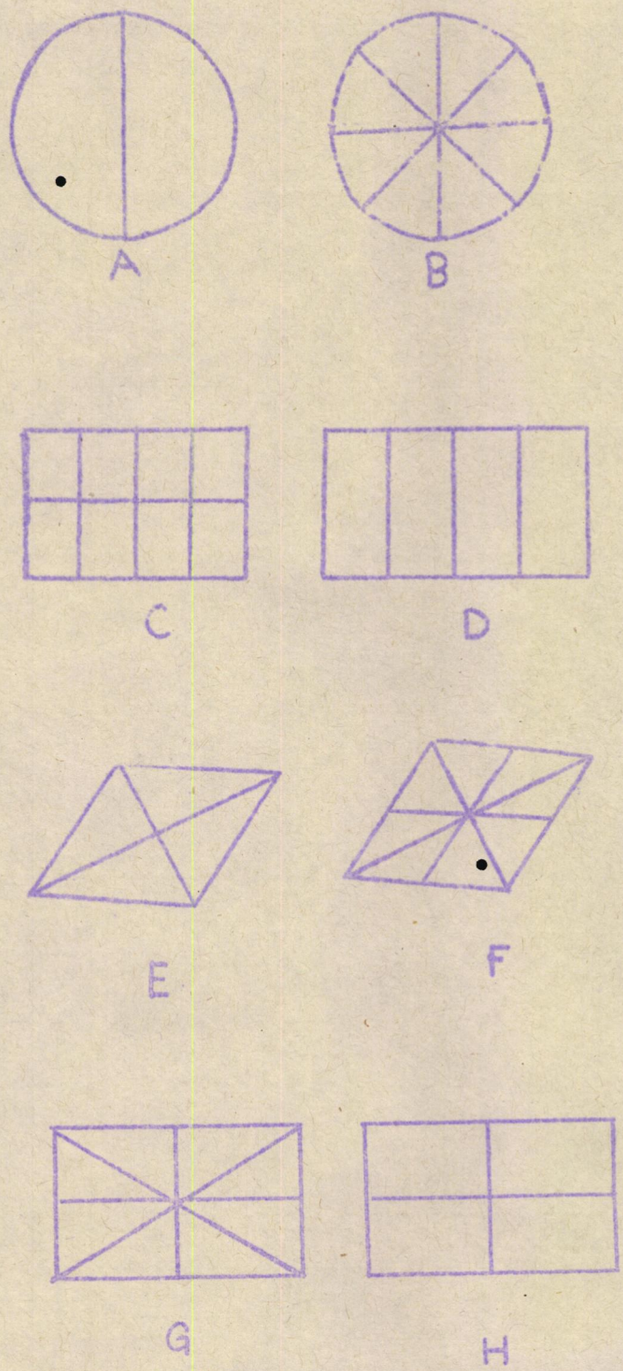

PINTE DE ACÔRDO COM A FRAÇÃO:

FIGURA	FRAÇÃO
A	$\frac{1}{4}$
B	$\frac{2}{8}$
C	$\frac{2}{8}$
D	$\frac{1}{4}$
E	$\frac{1}{4}$
F	$\frac{2}{8}$
G	$\frac{2}{8}$
H	$\frac{1}{4}$

Qual é maior: $\frac{1}{4}$ ou $\frac{2}{3}$? .....

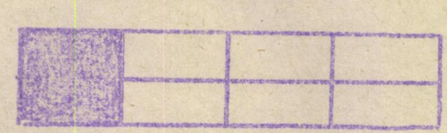

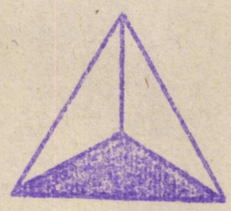

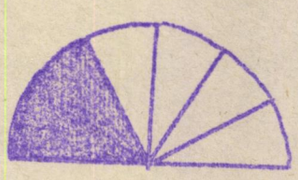

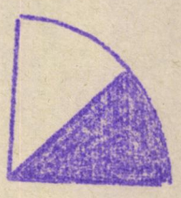

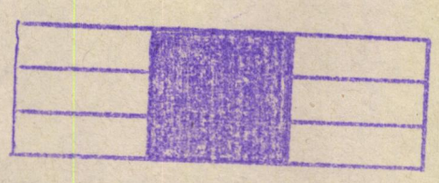

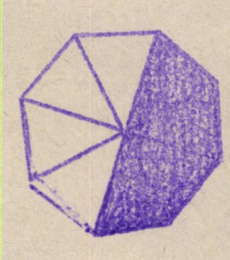

Associar as figuras às frações correspondentes:

$\frac{1}{2}$

$\frac{1}{3}$

$\frac{1}{4}$

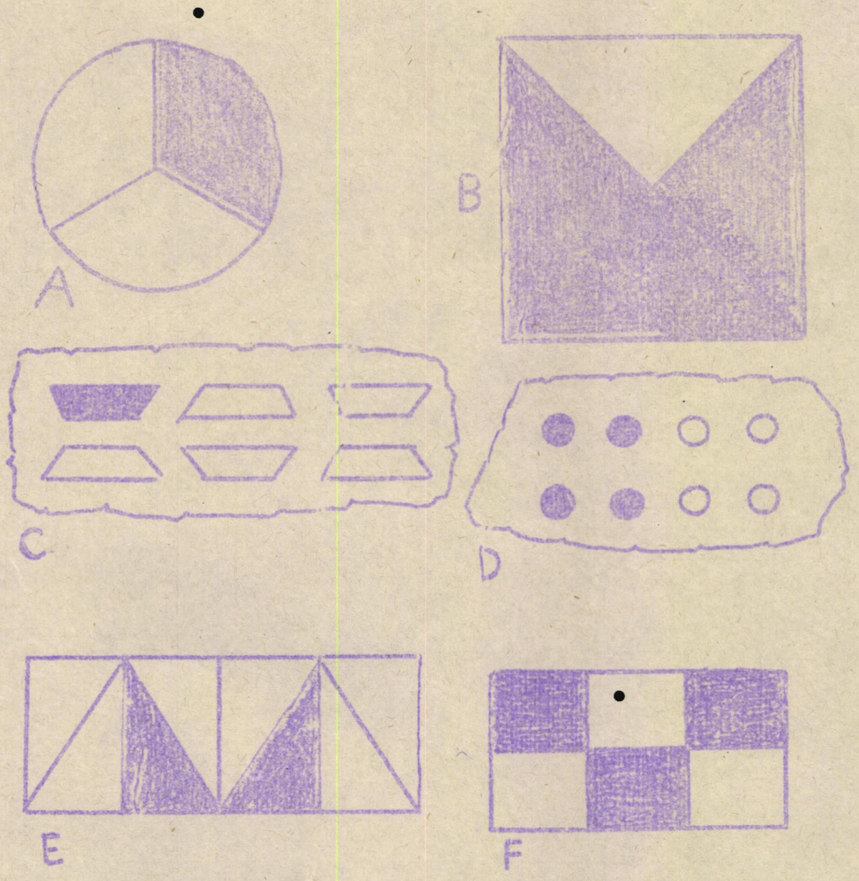

Complete o quadro de acôrdo com as figuras:

FIGURA	PARTES PINTADAS	TOTAL DAS PARTES	FRAÇÃO
A	1	3	$\frac{1}{3}$
B			
C			
D			
E			
F			

Secretaria de Educação e Cultura
Delegacia de Educação
Atividades didáticas para o trabalho de fração.
Curso de Mat. Reformulada
II ª etapa ~~Fração~~

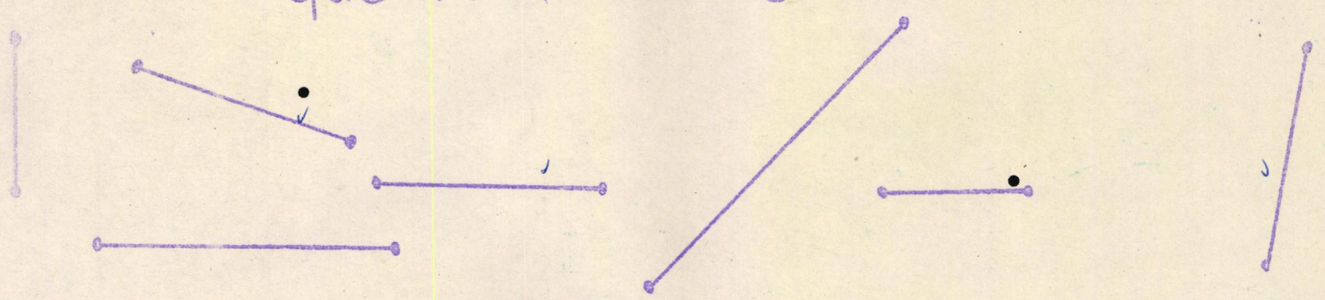

Cubra de azul os segmentos de mesmo comprimento que A B

Trace cinco segmentos de mesmo comprimento

Você traçou SEGMENTOS CONGRUENTES

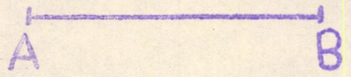

Trace três segmentos congruentes a

Quantos segmentos congruentes a ⊢——⊣ ?

A B

( )

( )

( )

( )

( )

( )

( )

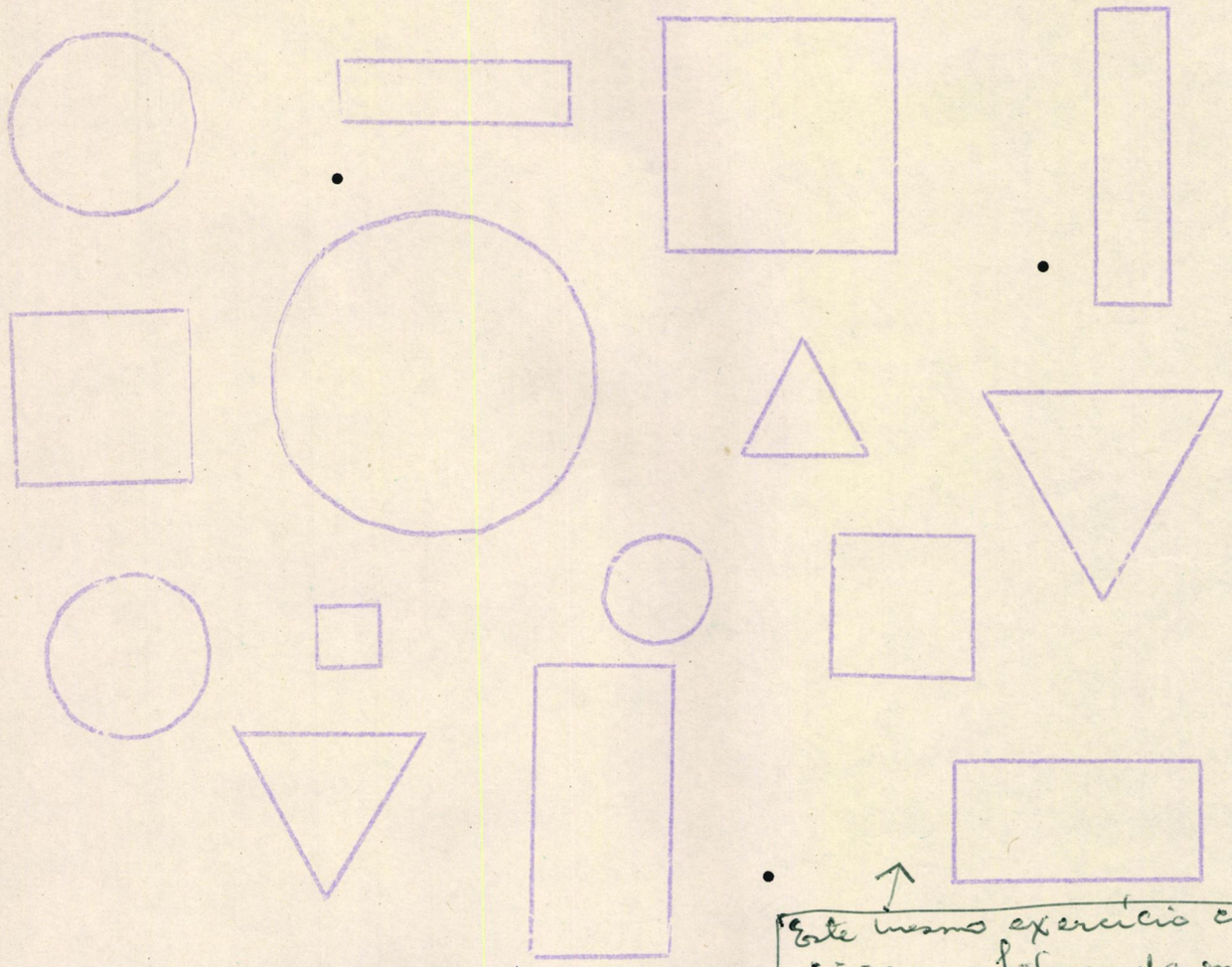

Pinte da mesma côr as figuras de mesma forma

Este mesmo exercício com a ordem: ..... figuras do mesmo tamanho.

Assinale as figuras em que tôdas as partes são do mesmo tamanho. Pinte uma das partes de cada figura assinalada.

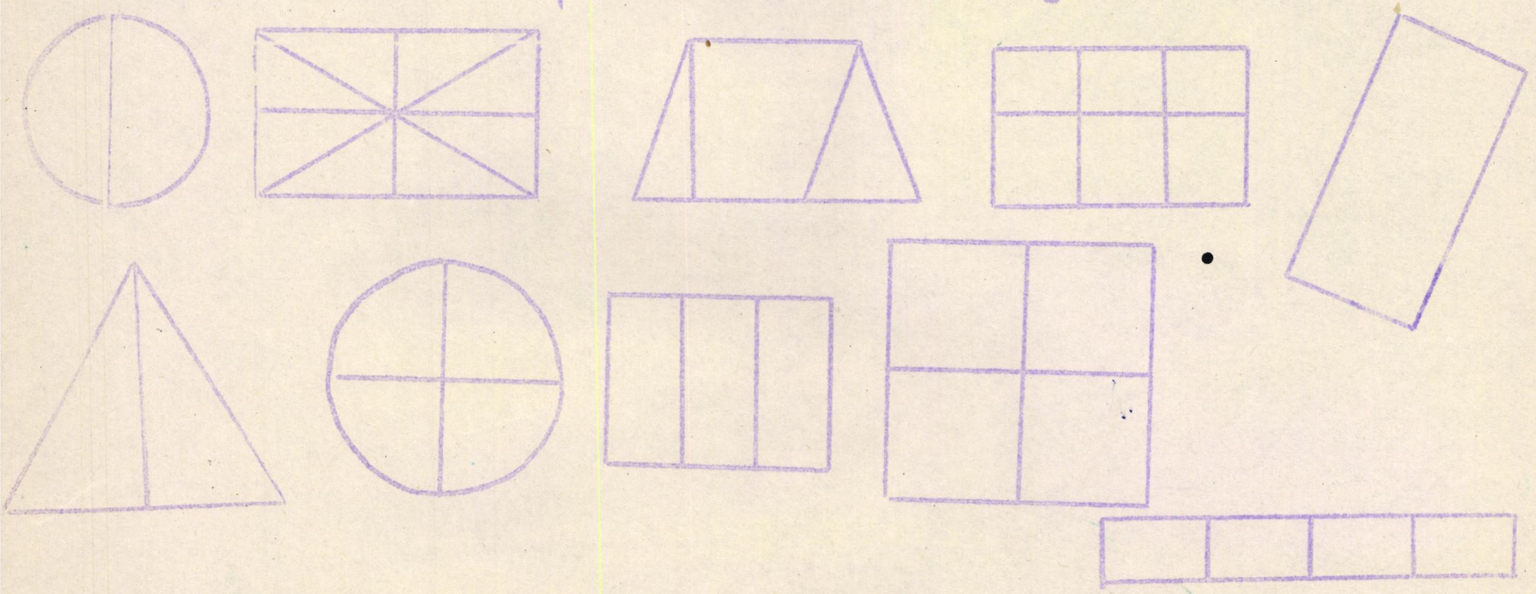

Complete o quadro de acôrdo com as figuras

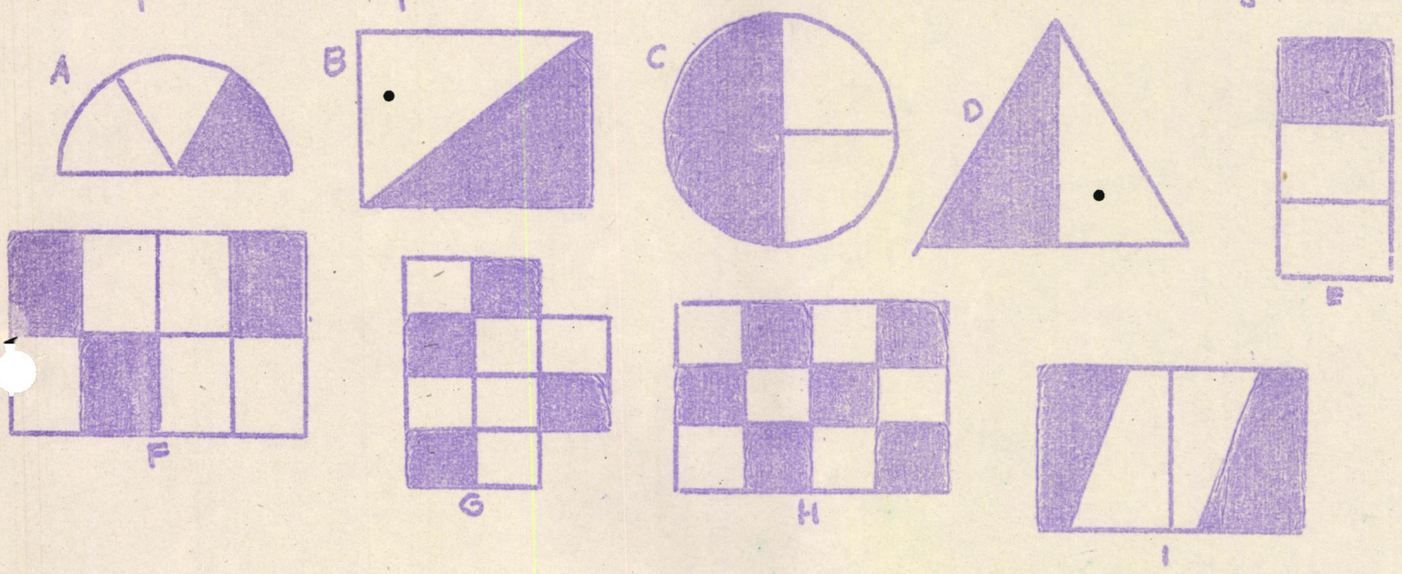

Figura	Partes pintadas	Total das partes	Par ordenado
A	1	3	(1,3)
B			
C			
D			
E			
F			
G			
H			
I			

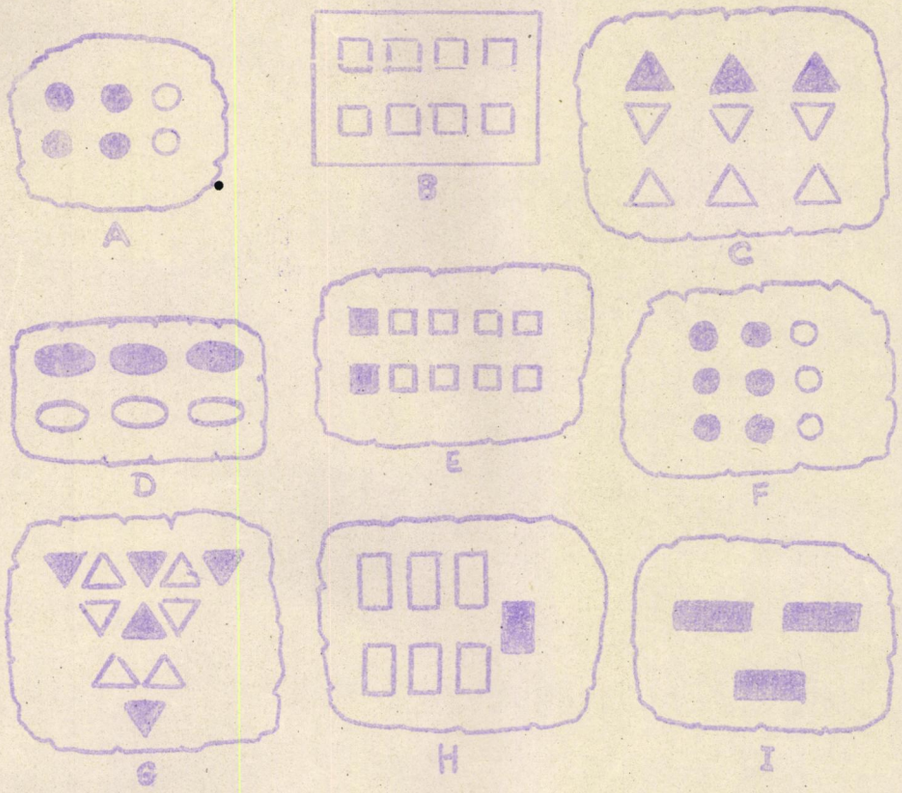

Complete o quadro de acôrdo com as figuras:

FIGURA	PARTES PINTADAS	PARTES CONGRUENTES	PAR ORDENADO
A	4	6	(4,6)
B			
C			
D			
E			
F			
G			
H			
I			

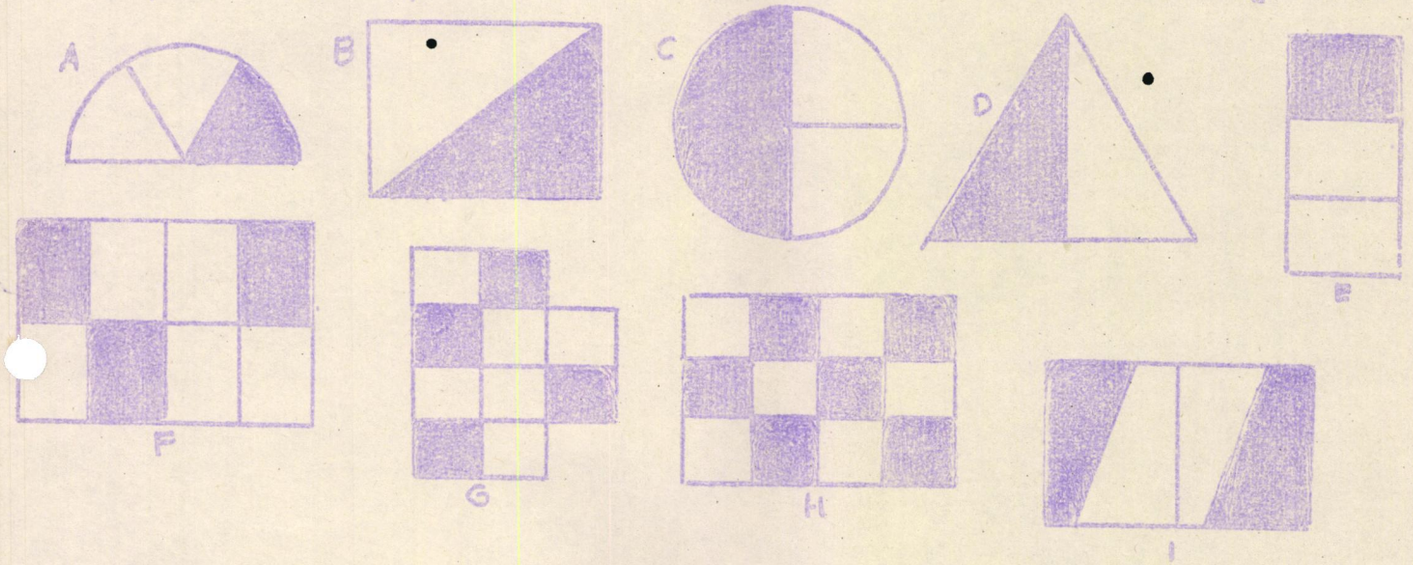

Complete o quadro de acôrdo com as figuras

Figura	Partes pintadas	Total das partes	Par ordenado
A	1	3	(1,3)
B			
C			
D			
E			
F			
G			
H			
I			

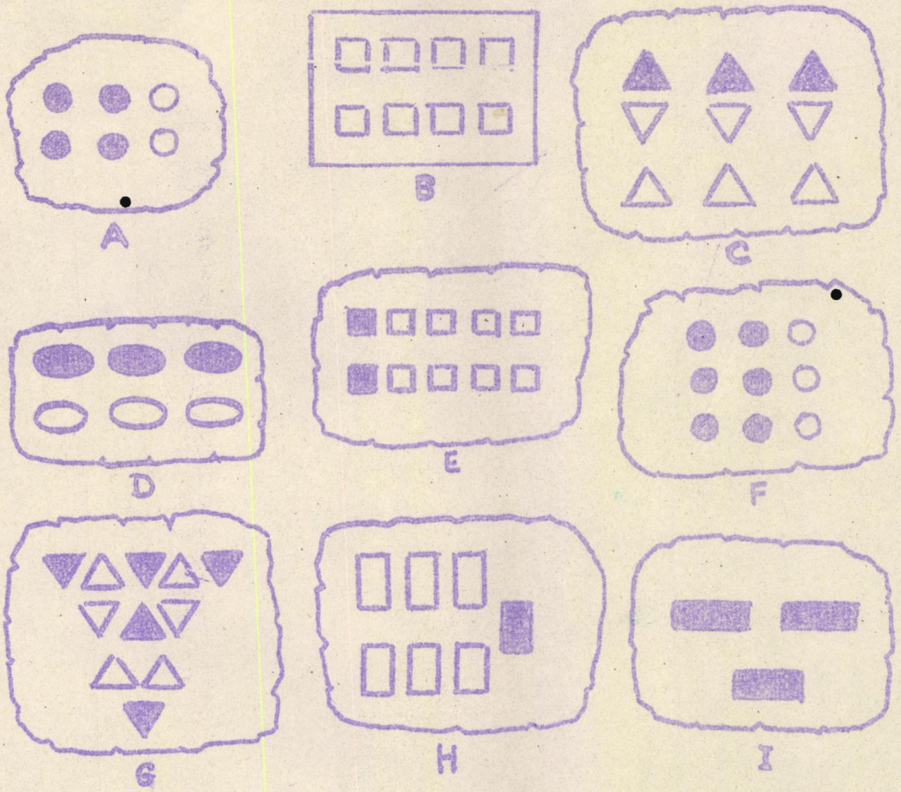

Complete o quadro de acôrdo com as figuras:

FIGURA	PARTES PINTADAS	~~PARTES CONSTITUINTES~~ Nº todas	PAR ORDENADO
A	4	6	(4,6)
B			
C			
D			
E			
F			
G			
H			
I			

PINTAR AS PARTES DE CADA FIGURA DE ACÔRDO COM O QUADRO:

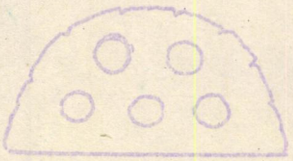

A

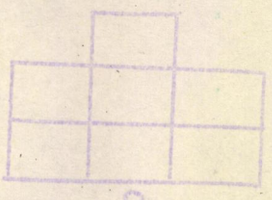

B

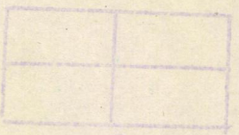

C

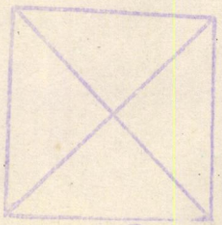

D

A	(2,5)
B	(3,7)
C	(1,4)
D	(3,4)
E	(1,5)
F	(3,5)
G	(4,4)
H	(3,6)
I	(5,5)

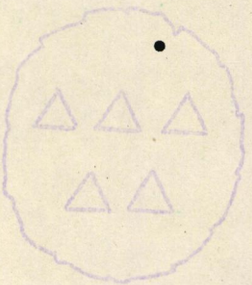

E

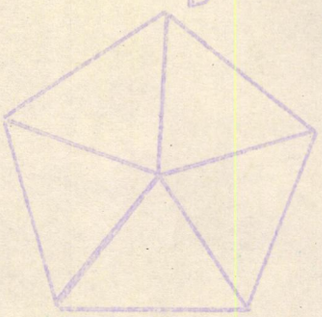

F

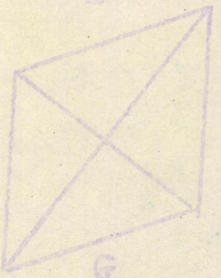

G

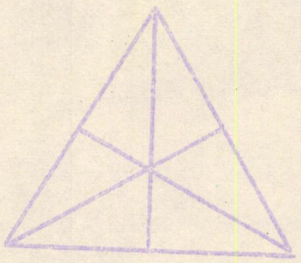

H

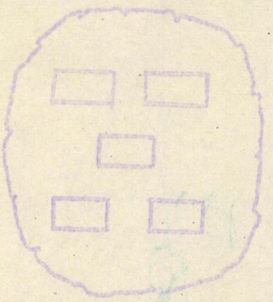

I

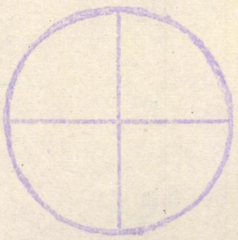

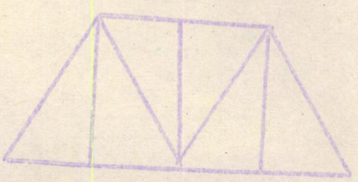

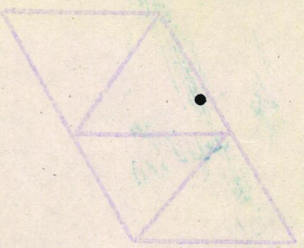

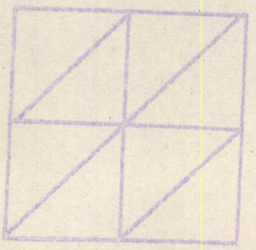

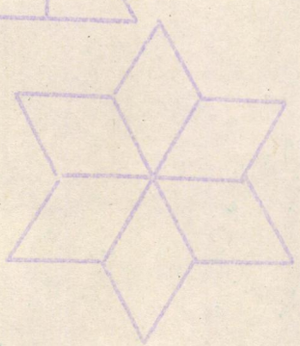

PINTE METADE DE CADA FIGURA E ASSOCIA O PAR ORDENADO CORRESPONDENTE:

Equipe colinas

VAMOS USAR FRAÇÃO

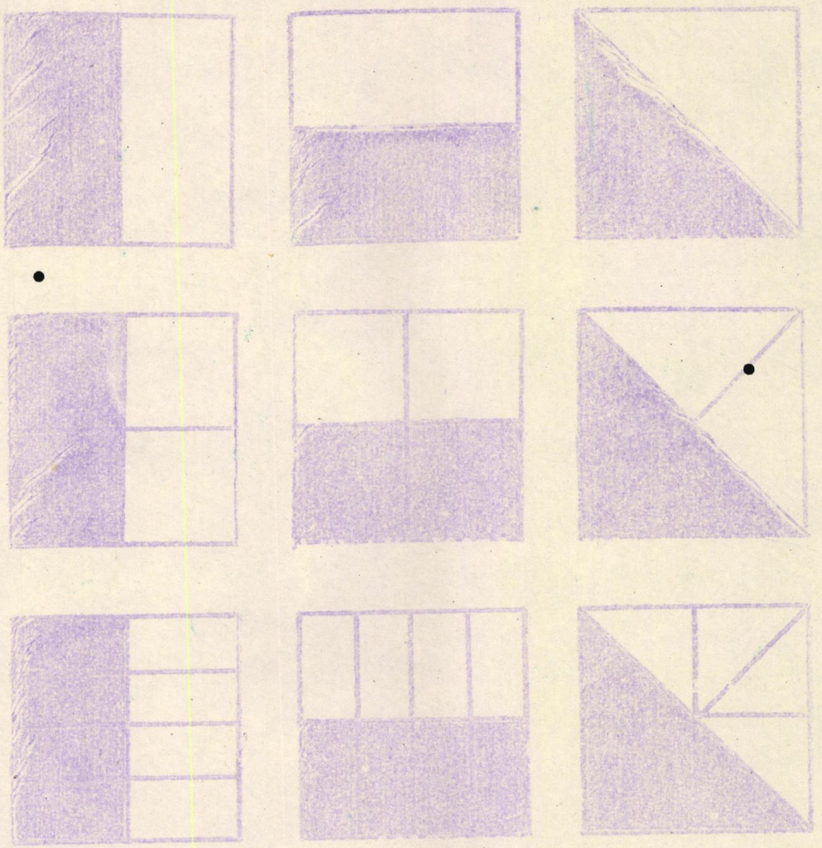

ASSOCIE A CADA FIGURA O PAR ORDENADO CORRESPONDENTE:

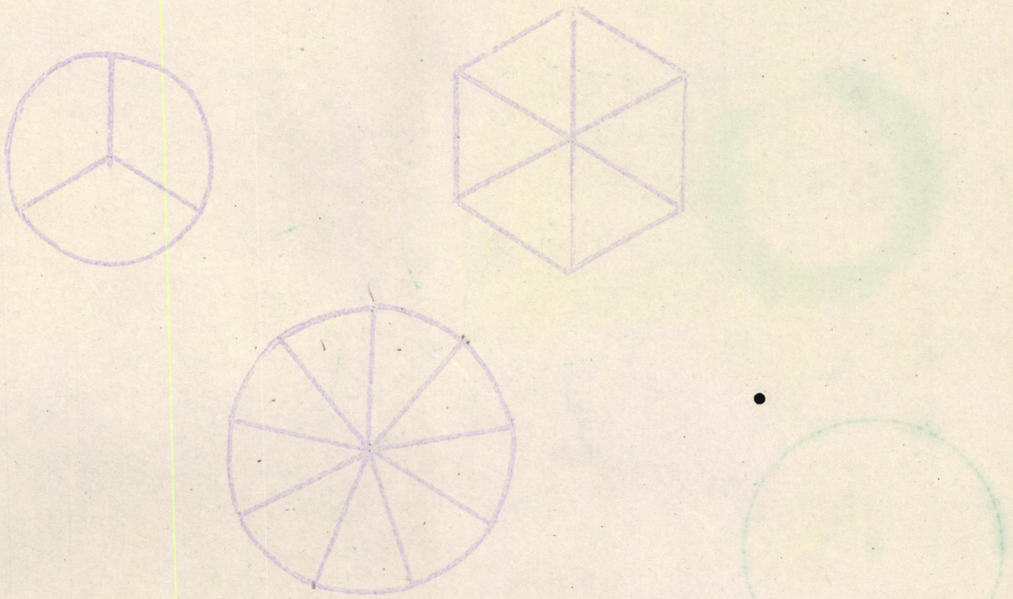

PINTE A TERÇA PARTE DE CADA FIGURA

E ASSOCIE O PAR ORDENADO CORRESPONDENTE:

Equivalência

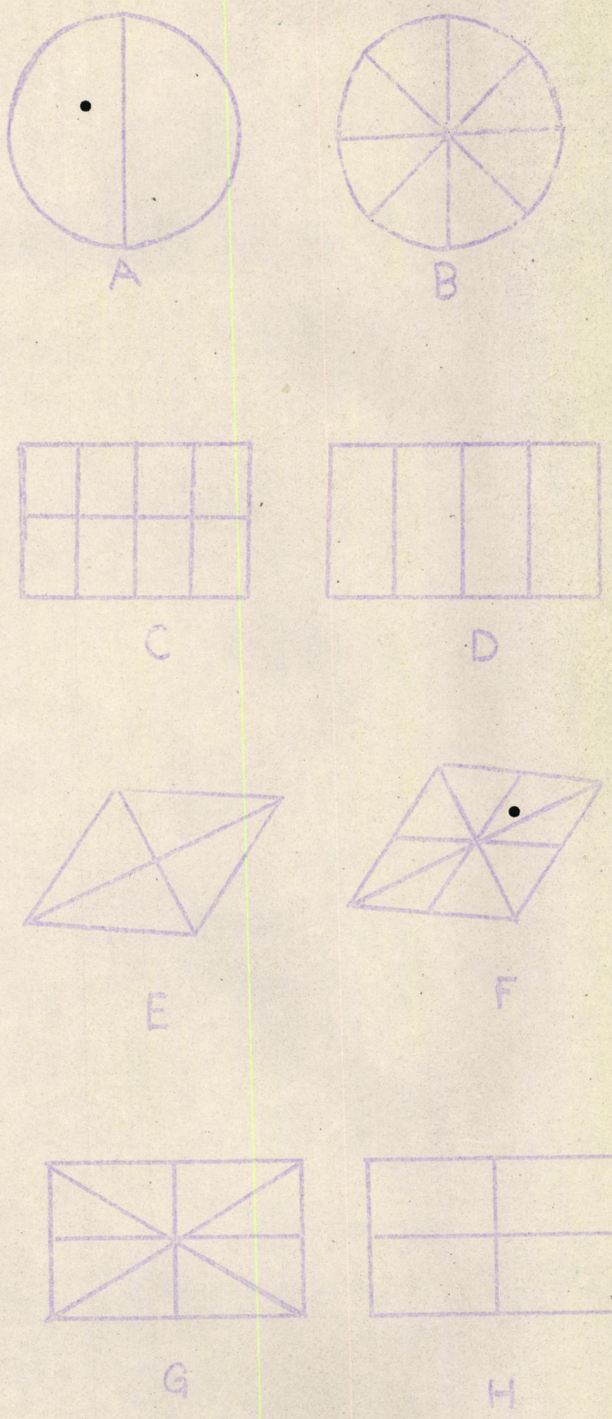

PINTE DE ACÔRDO COM A FRAÇÃO:

FIGURA	FRAÇÃO
A	$\frac{1}{4}$
B	$\frac{2}{8}$
C	$\frac{2}{8}$
D	$\frac{1}{4}$
E	$\frac{1}{4}$
F	$\frac{2}{8}$
G	$\frac{2}{8}$
H	$\frac{1}{4}$

Qual é maior: $\frac{1}{4}$ ou $\frac{2}{3}$? .....

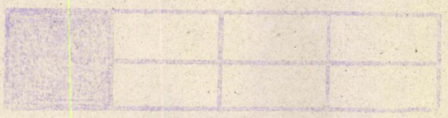

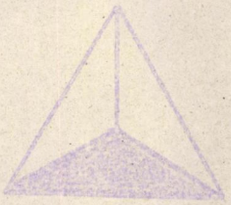

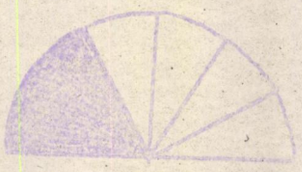

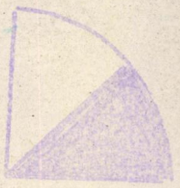

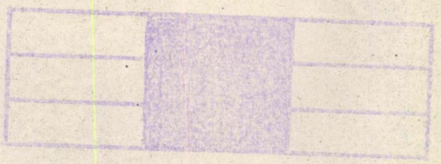

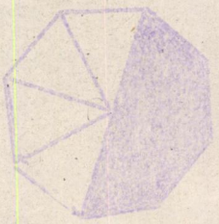

Associar as figuras às frações correspondentes.

$\frac{1}{2}$

$\frac{1}{3}$

$\frac{1}{4}$

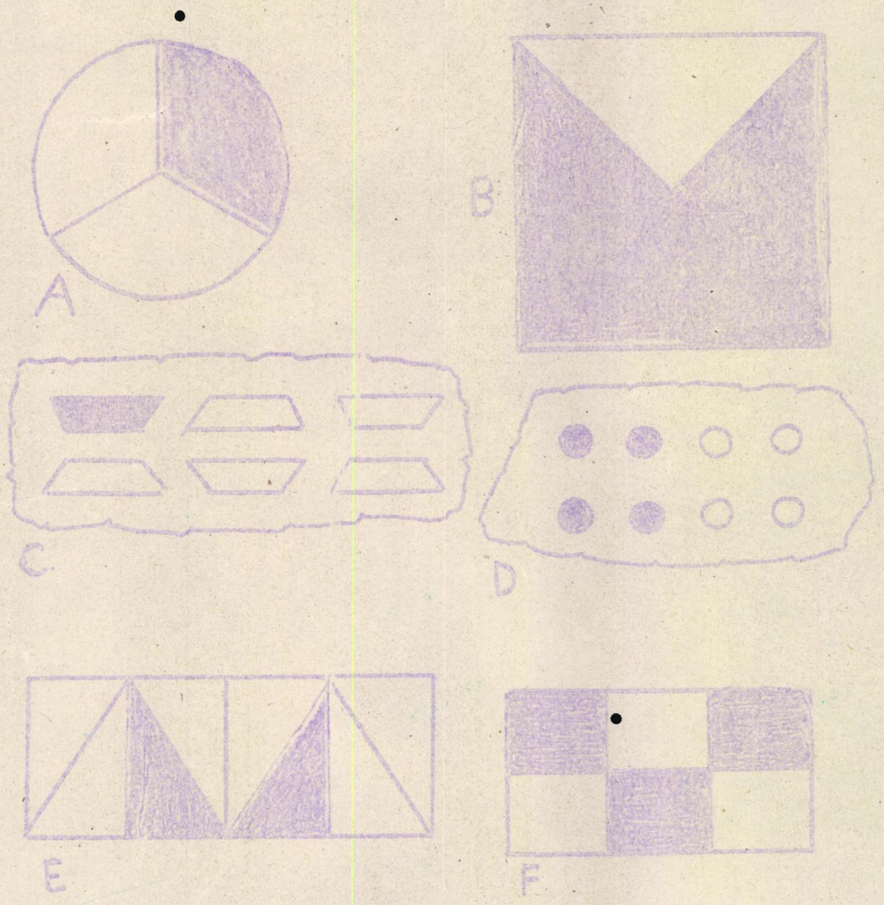

Complete o quadro de acôrdo com as figuras:

FIGURA	PARTES PINTADAS	TOTAL DAS PARTES	FRAÇÃO
A	1	3	$\frac{1}{3}$
B			
C			
D			
E			
F			